How Many You Can Count?

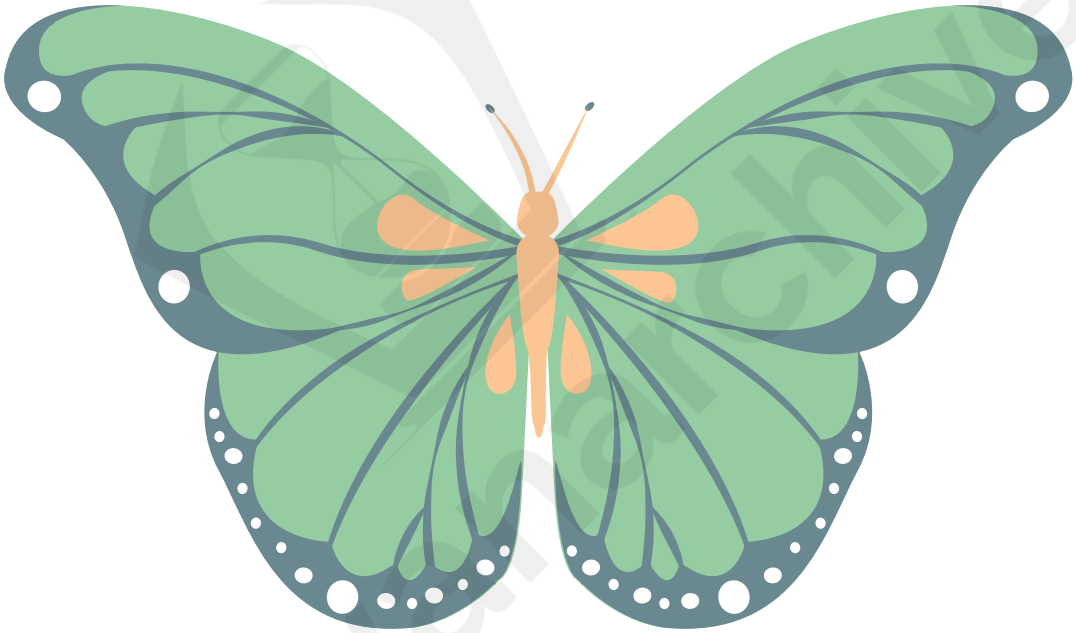

Count the image below & trace the right box

3	1	7

egyanarchive

How Many You Can Count?

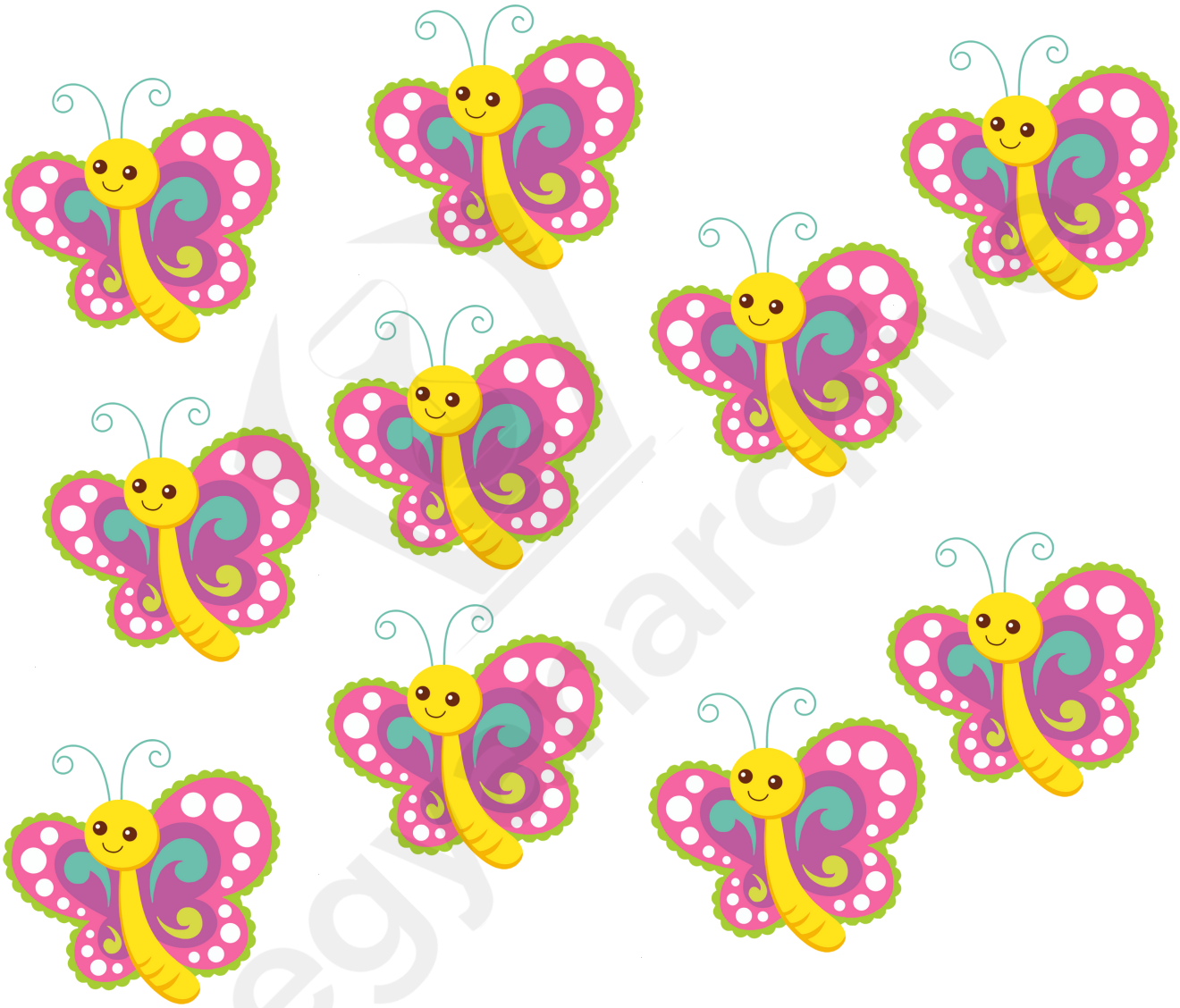

Count the image below & trace the right box

8	10	9

How Many You Can Count?

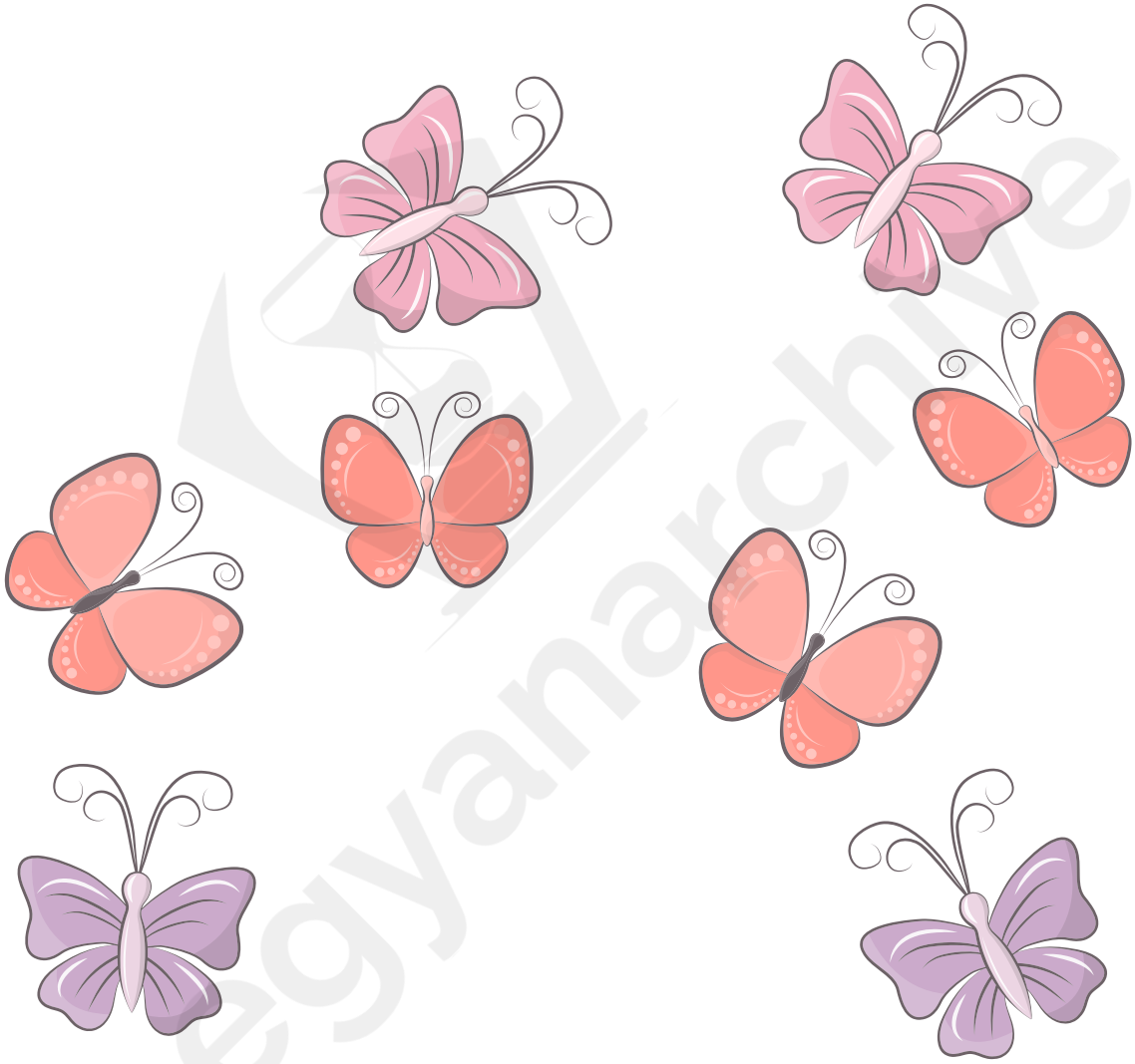

Count the image below & trace the right box

0	8	7

egyanarchive

How Many You Can Count?

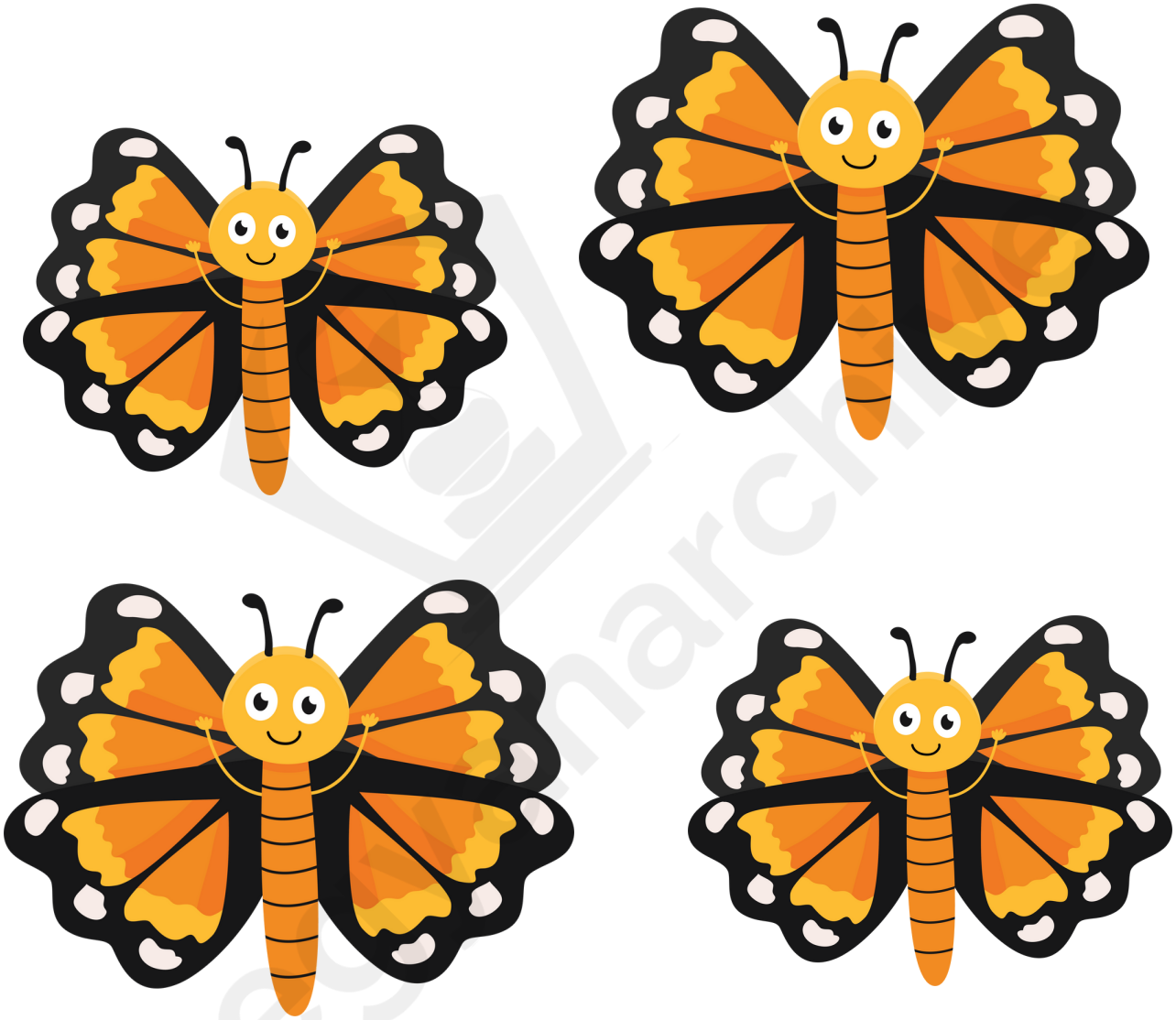

Count the image below & trace the right box

3	4	5

How Many You Can Count?

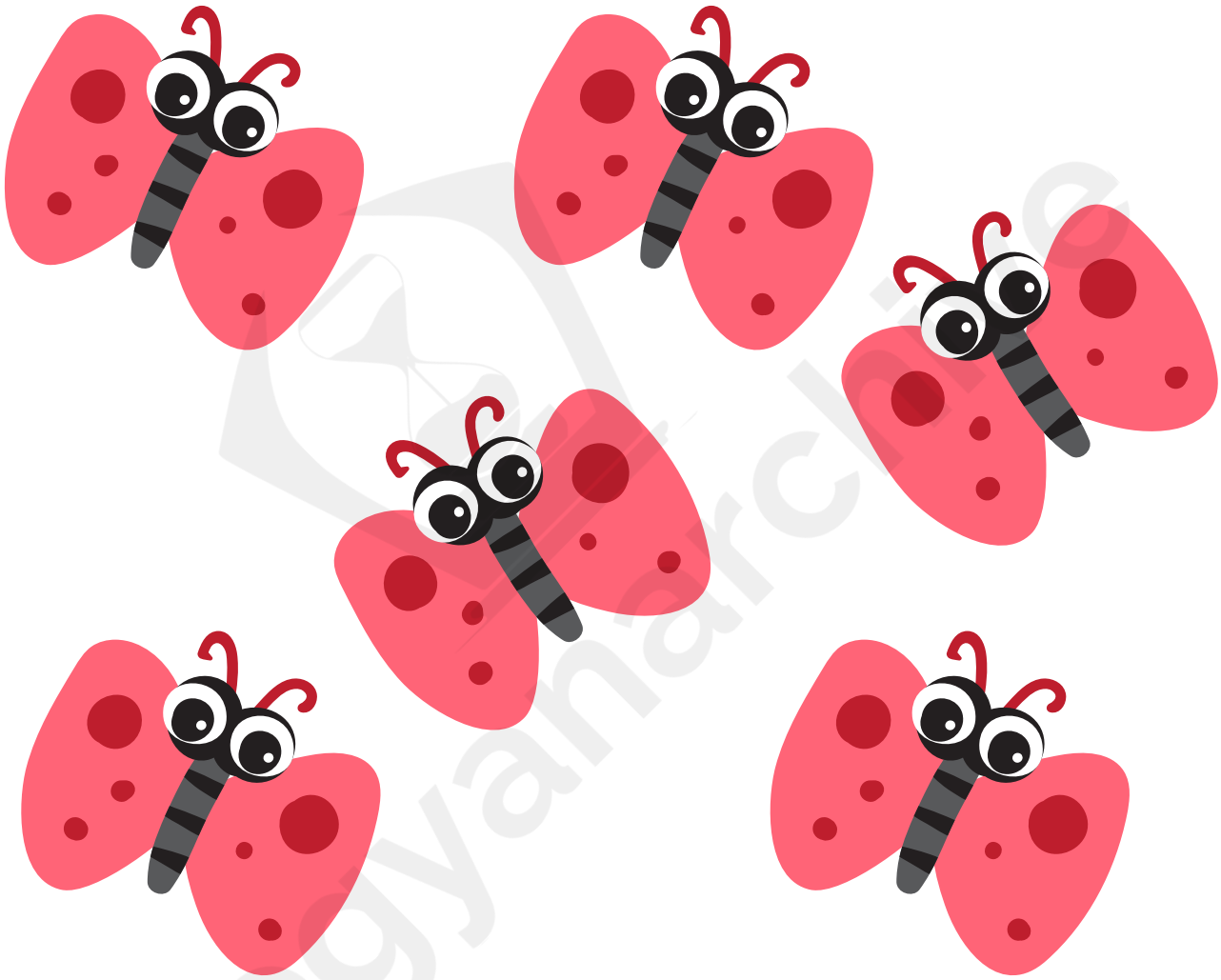

Count the image below & trace the right box

8	6	7

egyanarchive

How Many You Can Count?

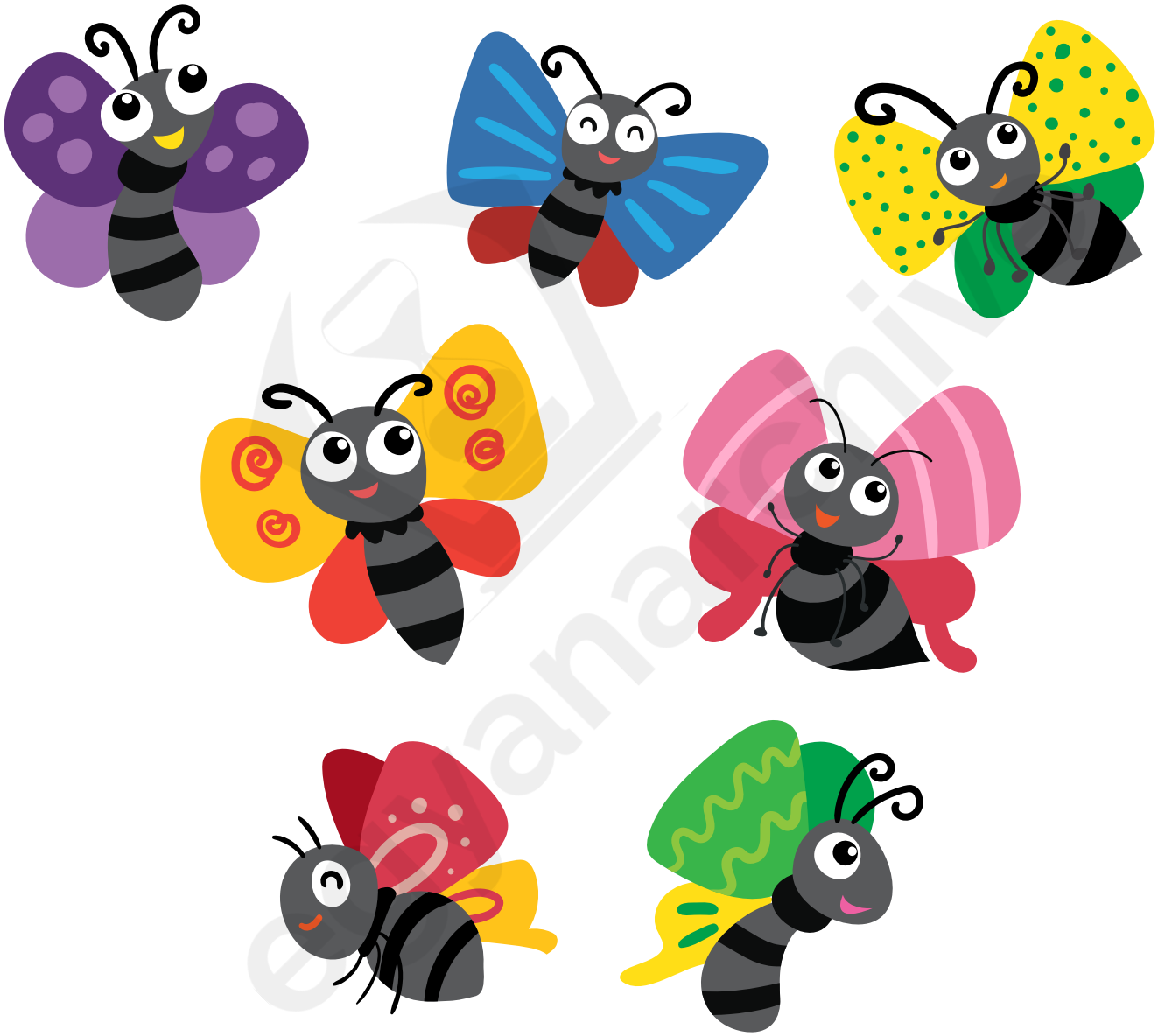

Count the image below & trace the right box

3	1	7

How Many You Can Count?

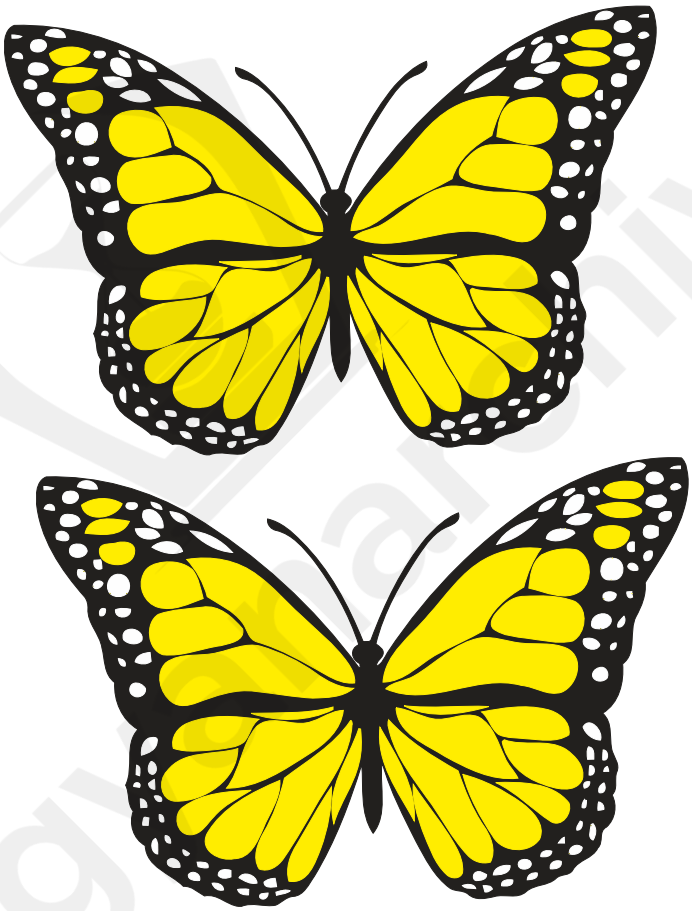

Count the image below & trace the right box

2	8	7

egyptarchive

How Many You Can Count?

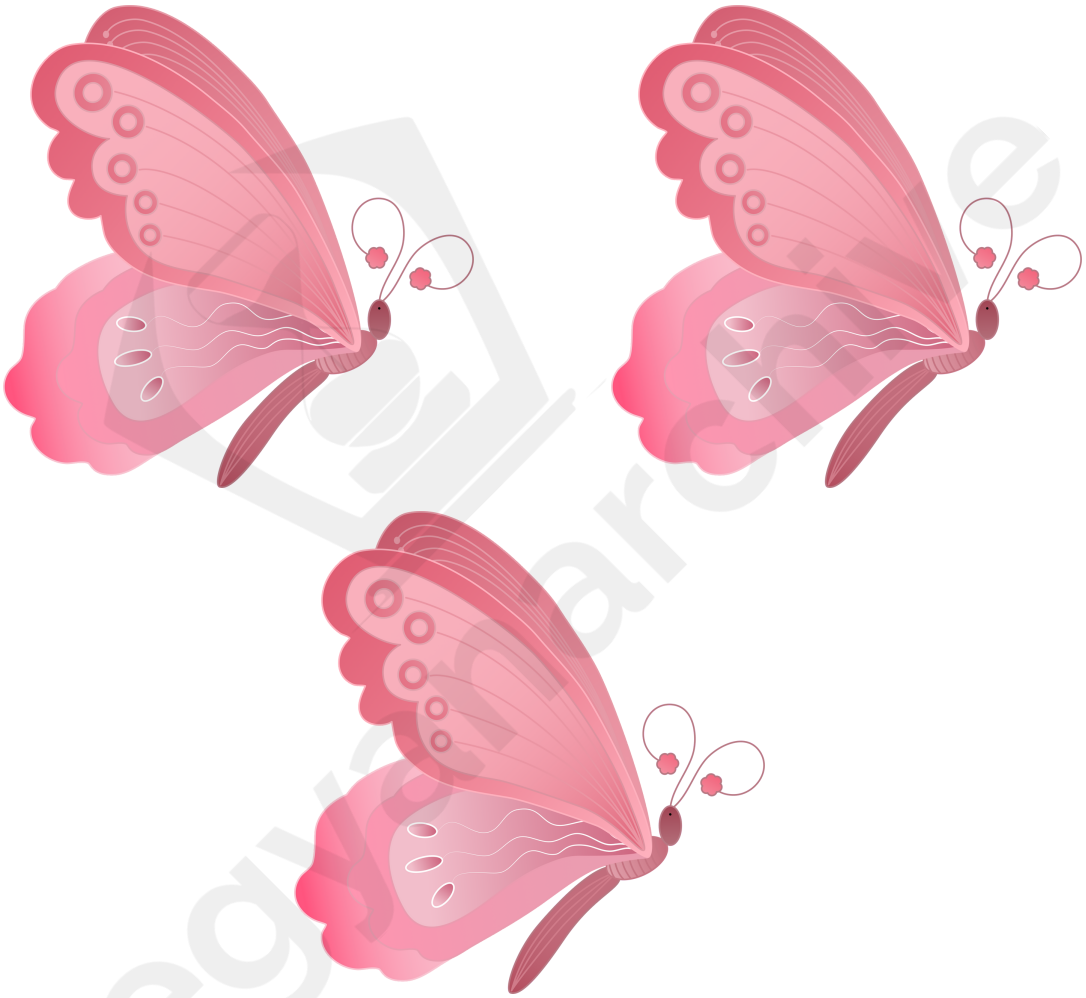

Count the image below & trace the right box

3	4	5

egyptarchive

How Many You Can Count?

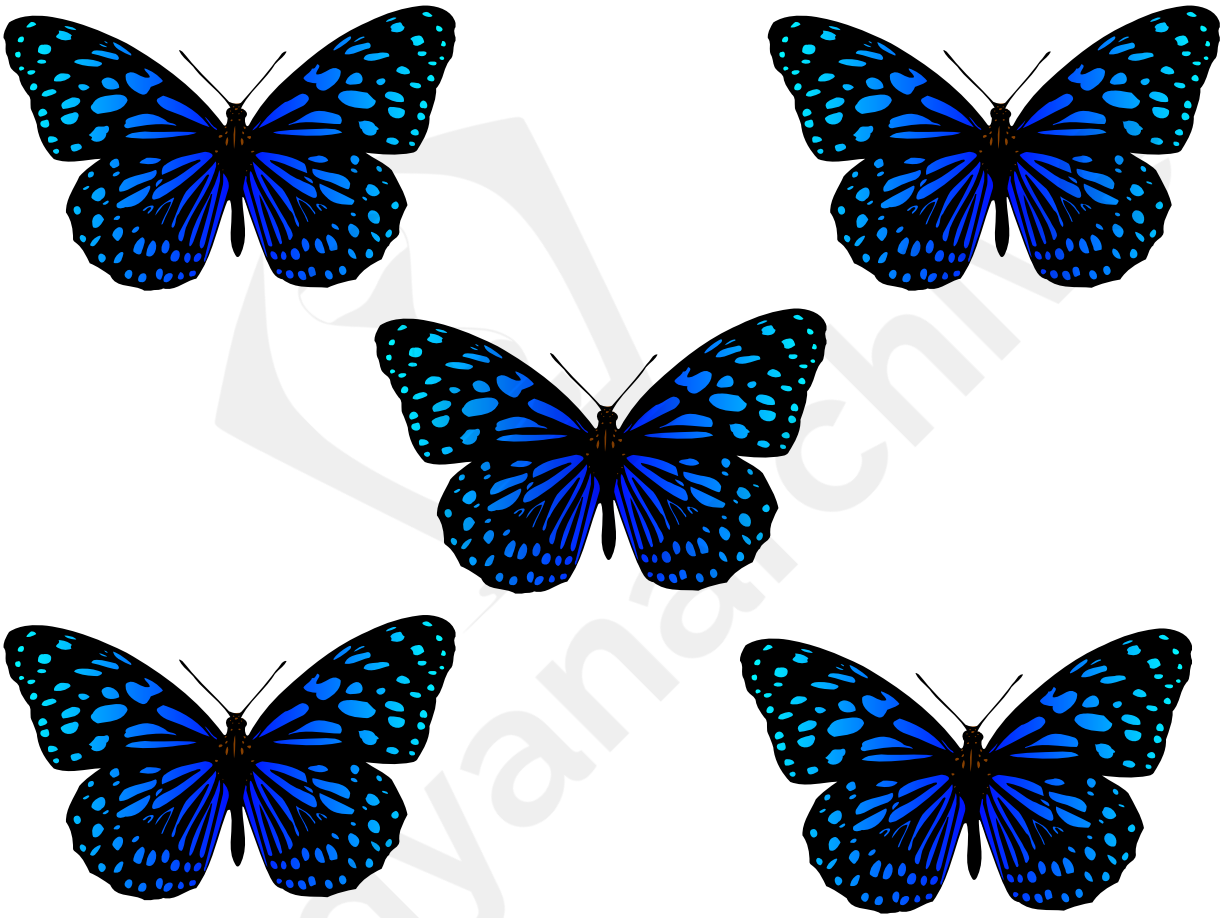

Count the image below & trace the right box

3	5	7

egyanachi

How Many You Can Count?

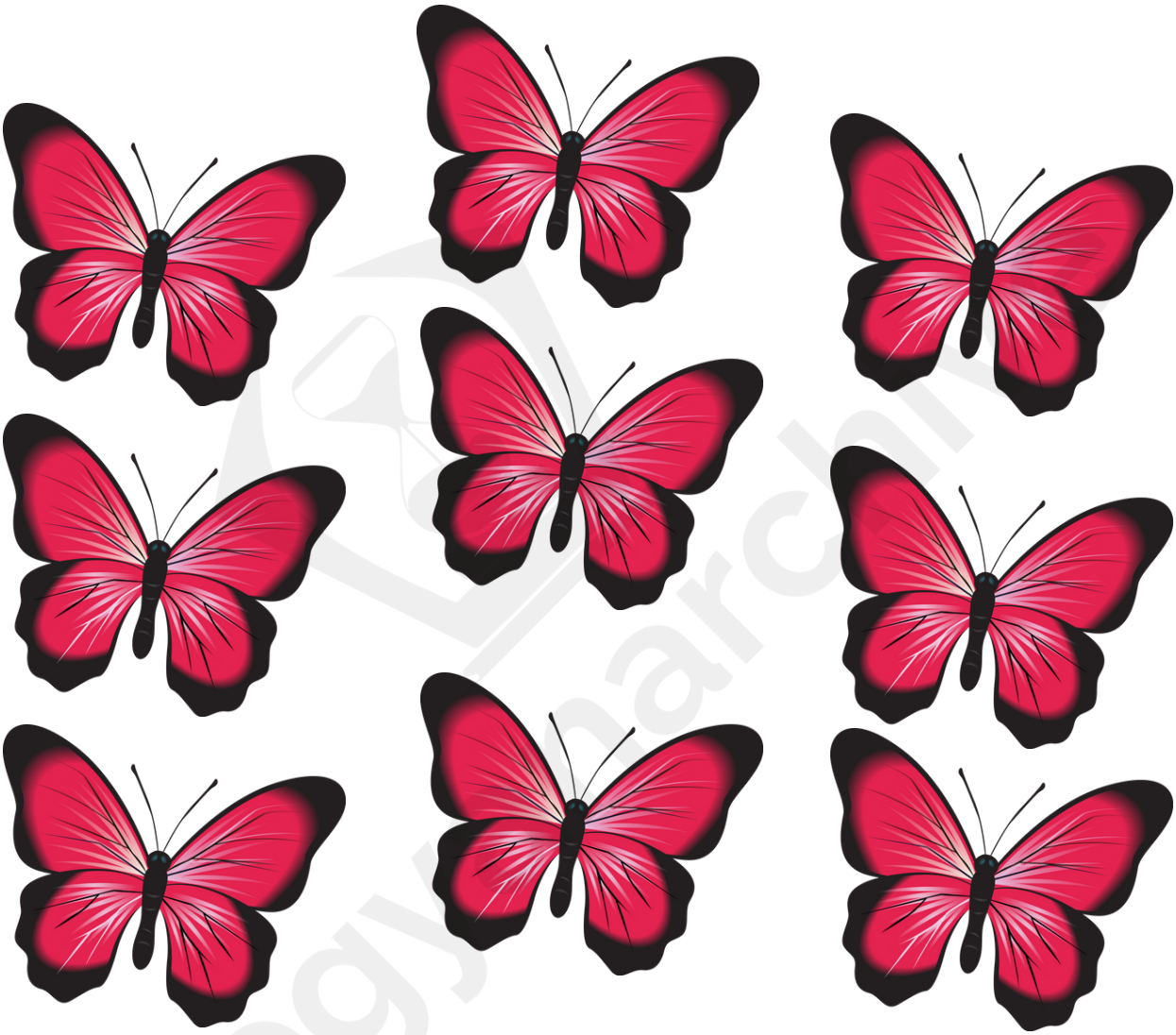

Count the image below & trace the right box

7	9	8

egyptmarch

How Many You Can Count?

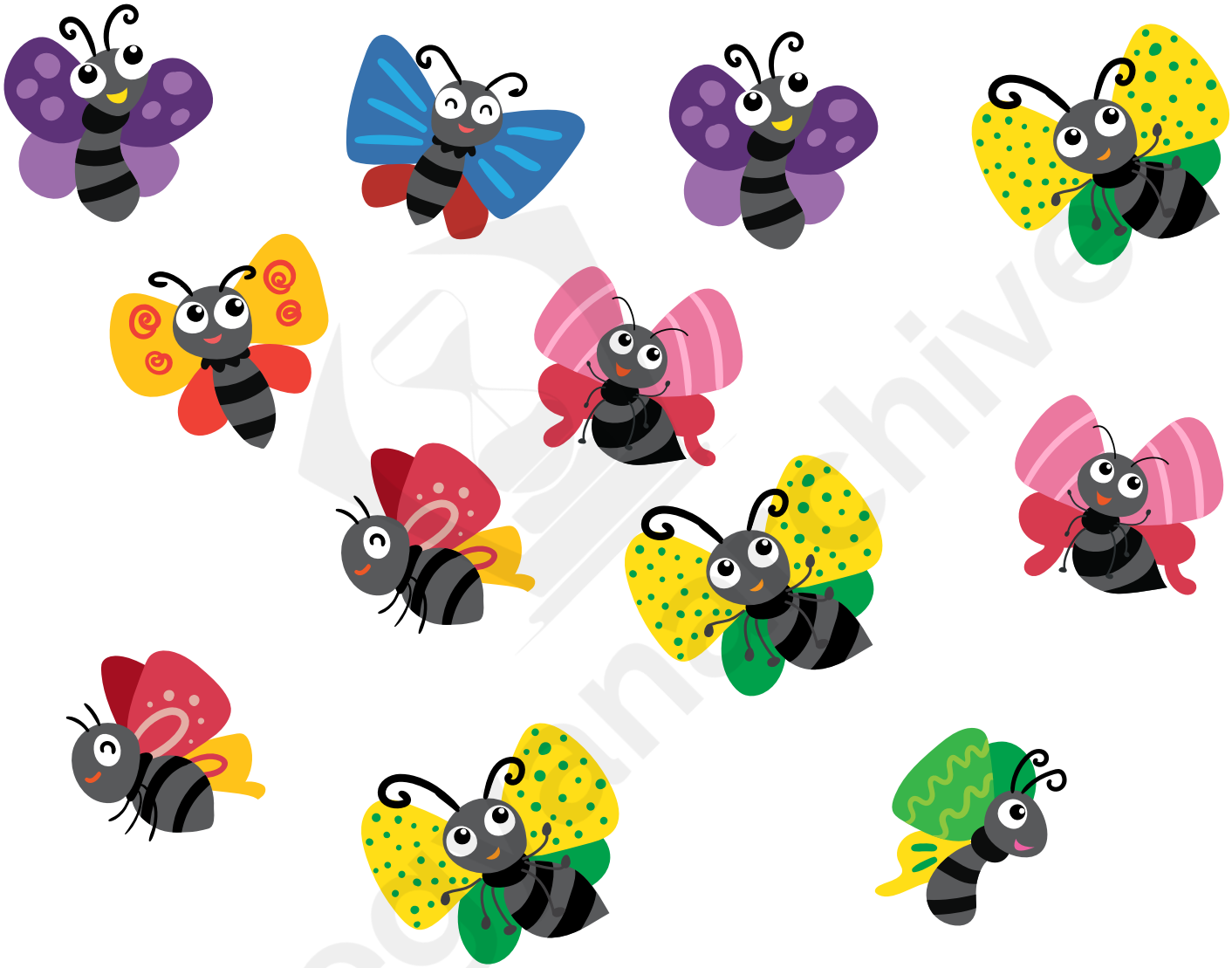

Count the image below & trace the right box

12	14	17

How Many You Can Count?

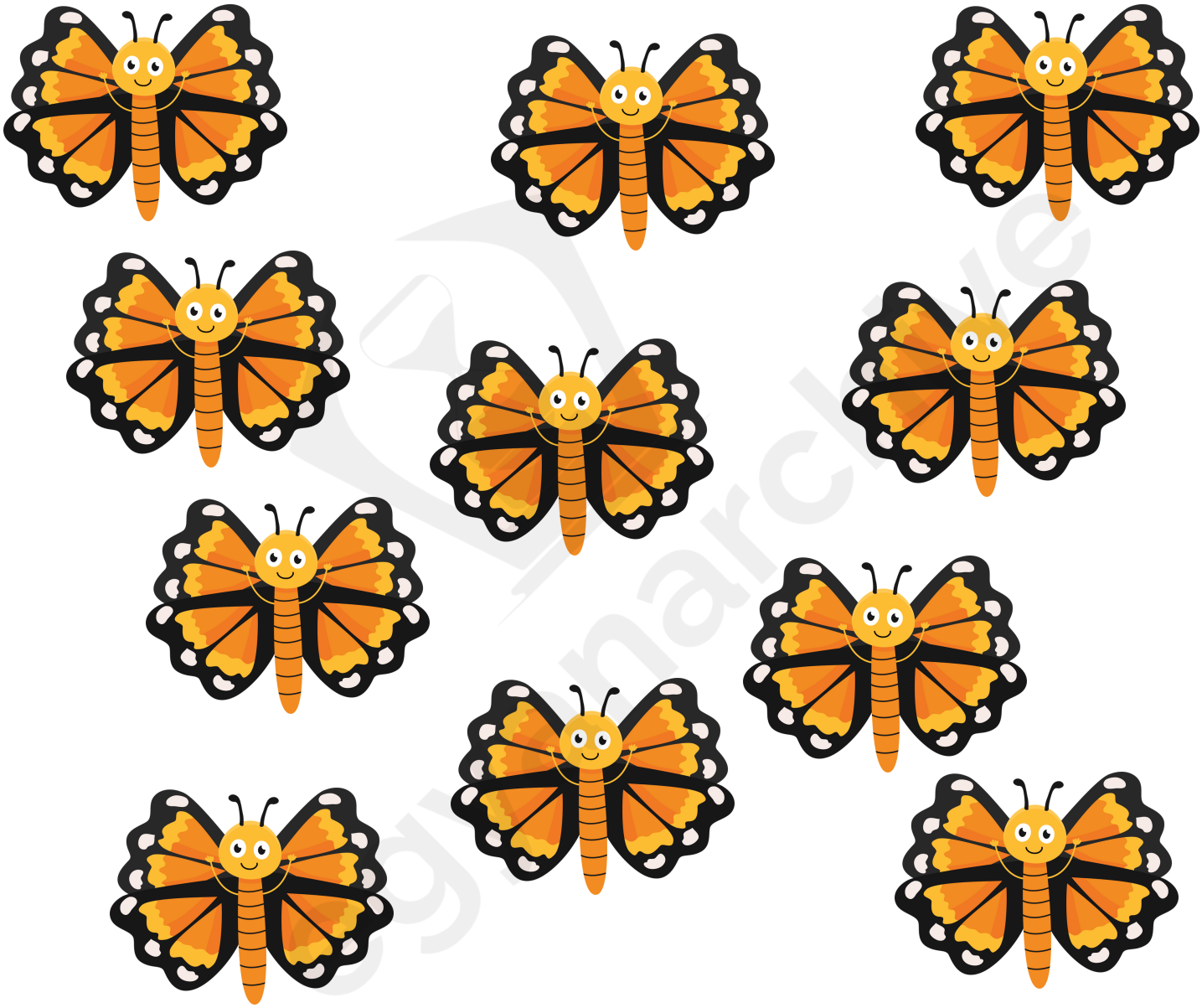

Count the image below & trace the right box

11	12	13

How Many You Can Count?

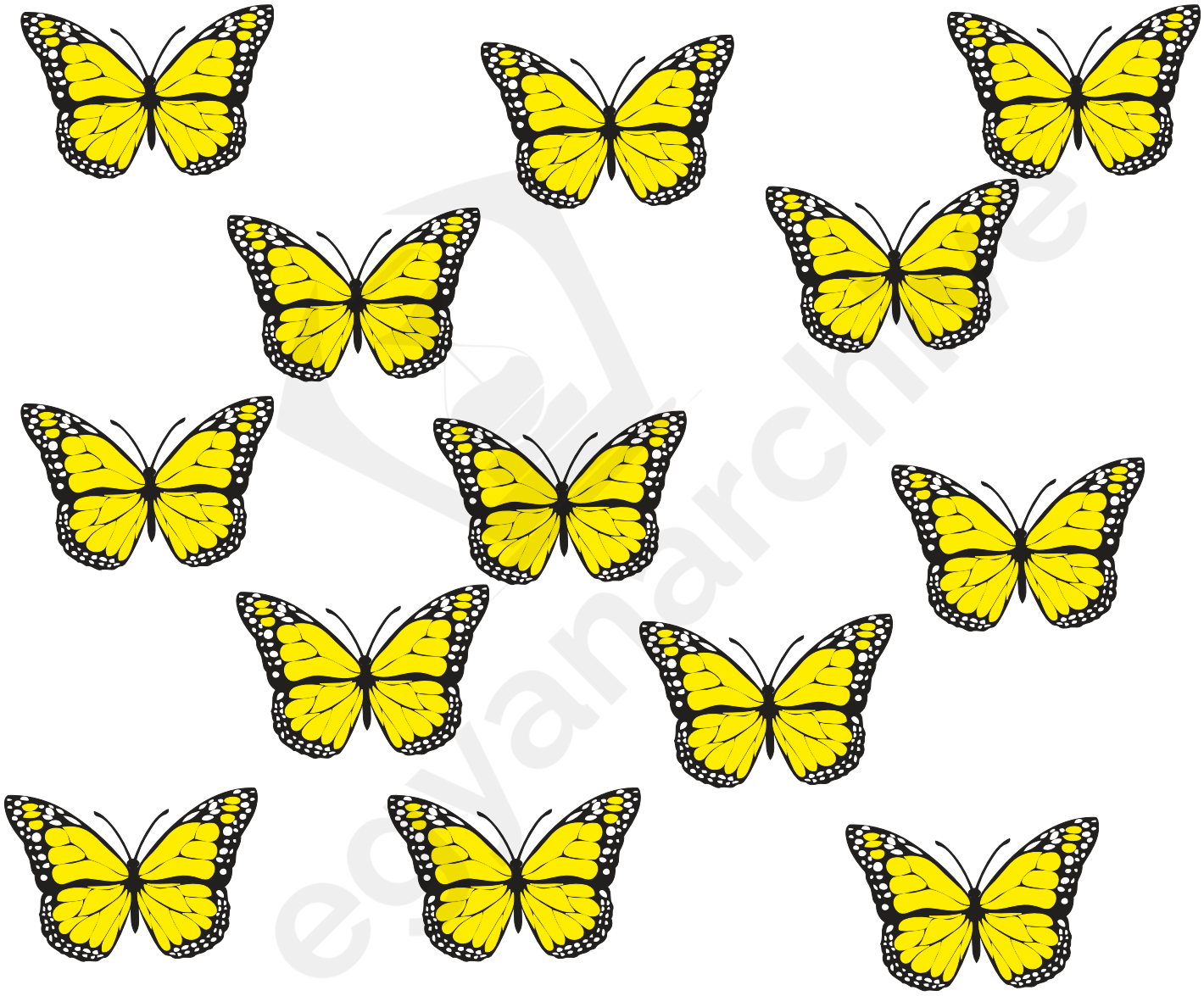

Count the image below & trace the right box

12	13	17

eslyanarchive

How Many You Can Count?

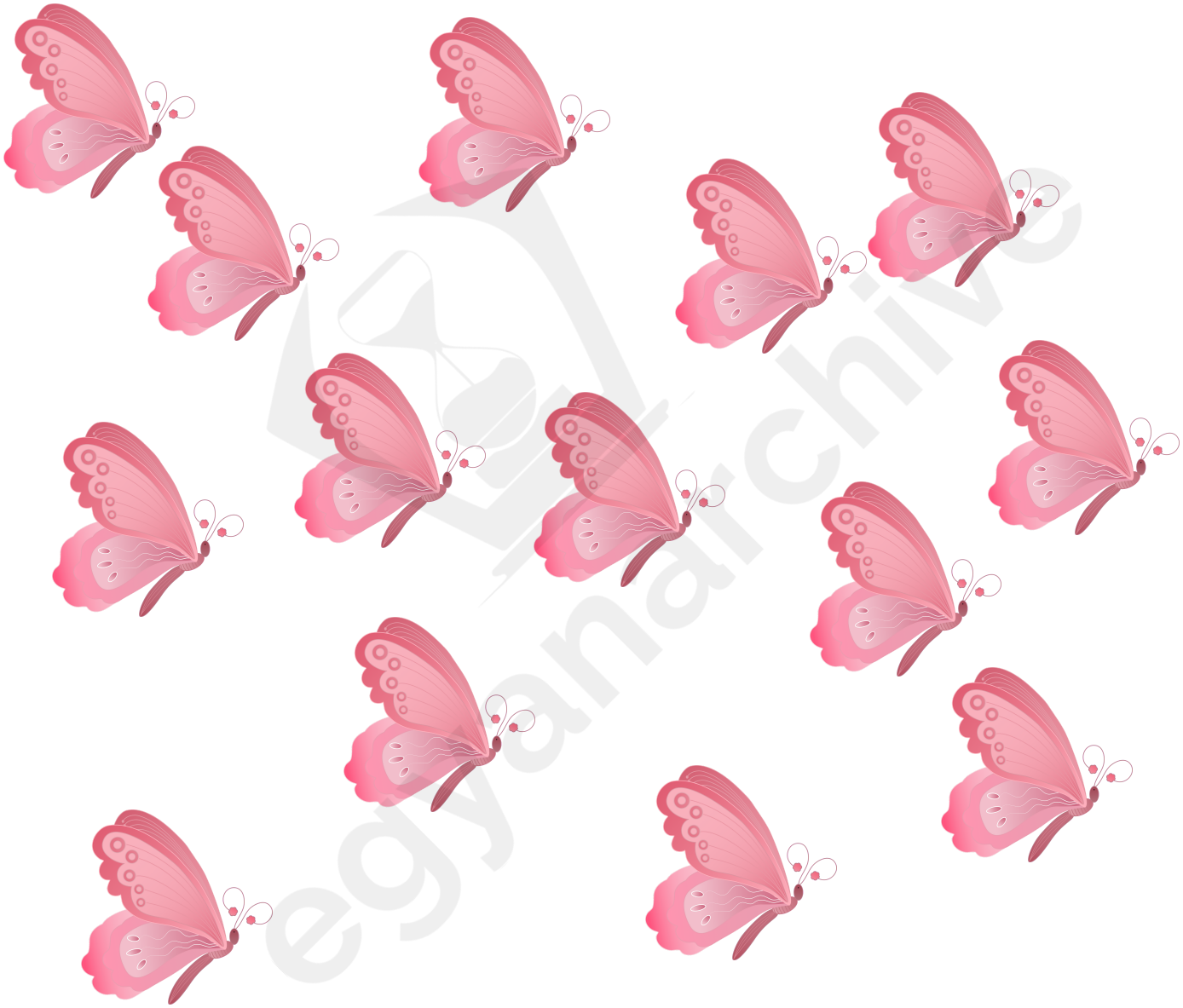

Count the image below & trace the right box

13	14	15

egyanarchive

How Many You Can Count?

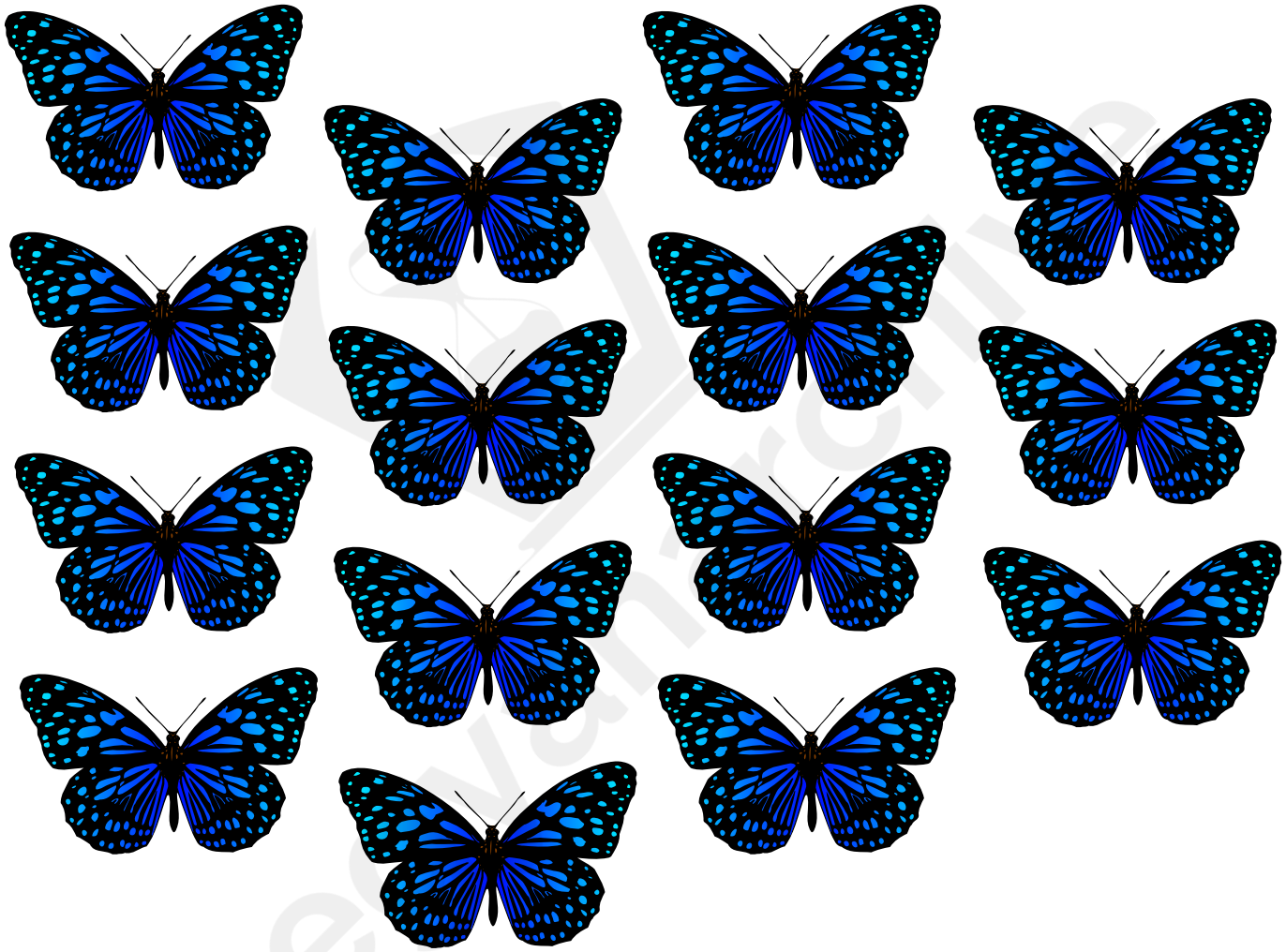

Count the image below & trace the right box

13	17	15

How Many You Can Count?

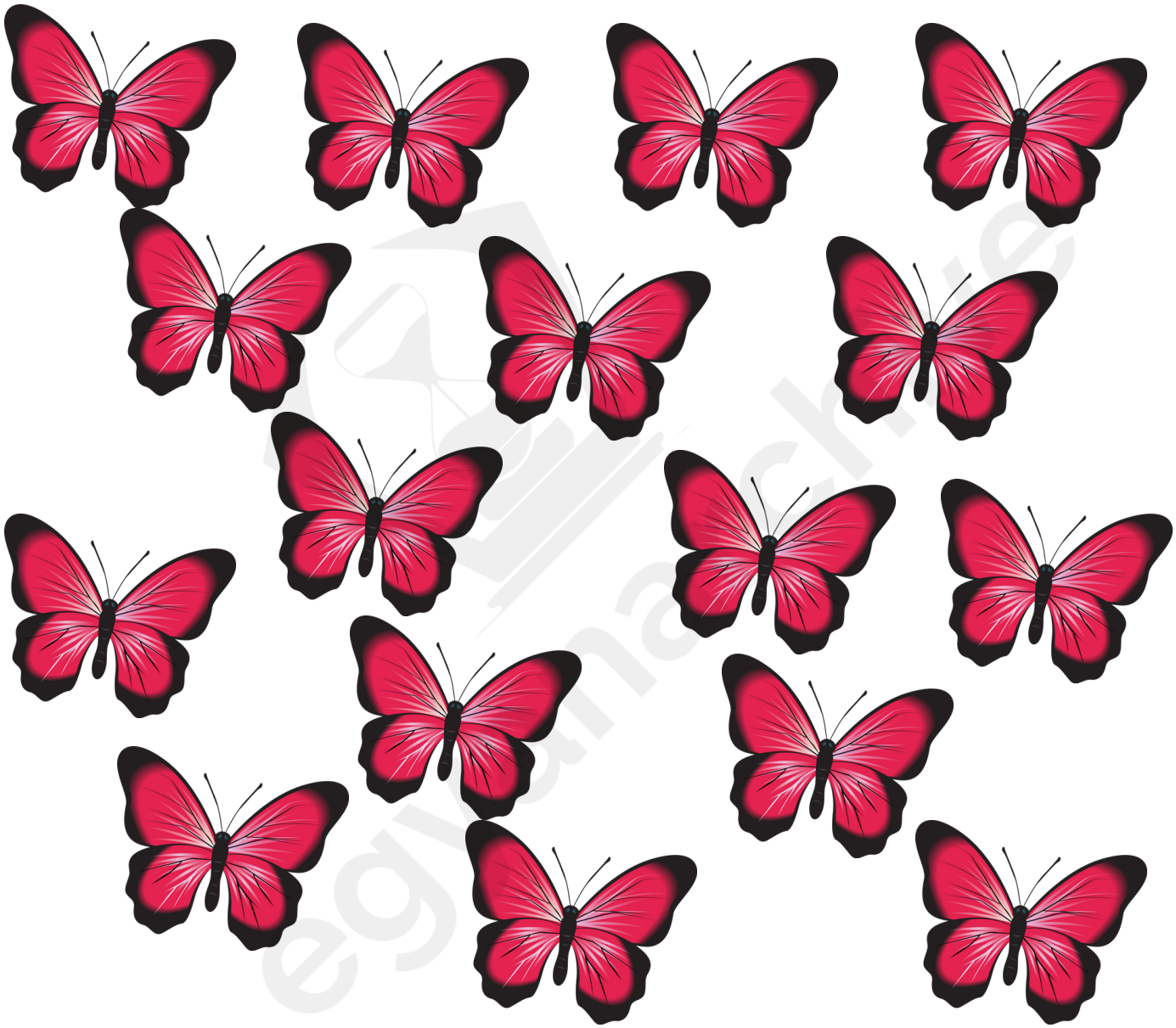

Count the image below & trace the right box

16	19	18

egyanschool

How Many You Can Count?

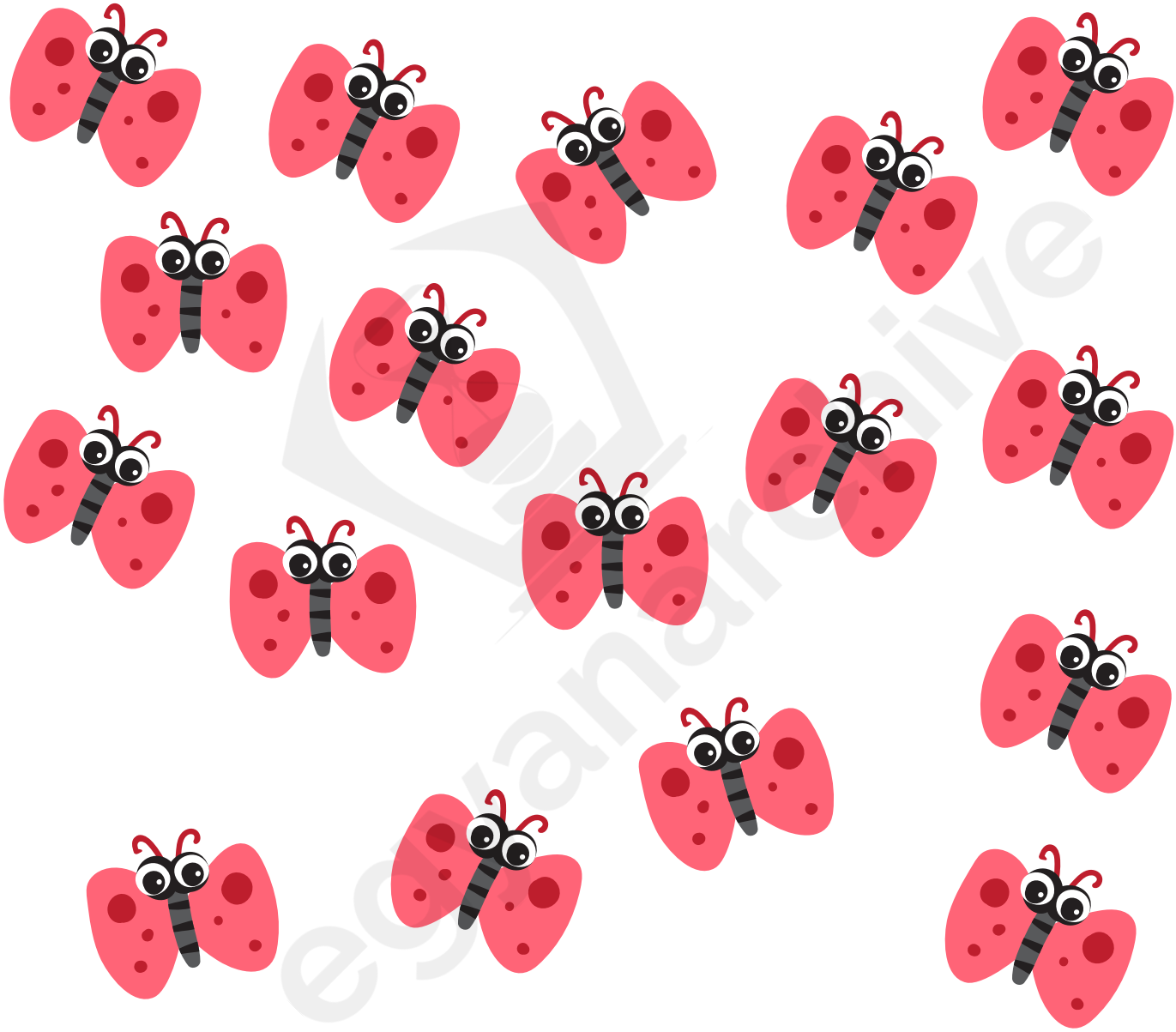

Count the image below & trace the right box

18	16	17

How Many You Can Count?

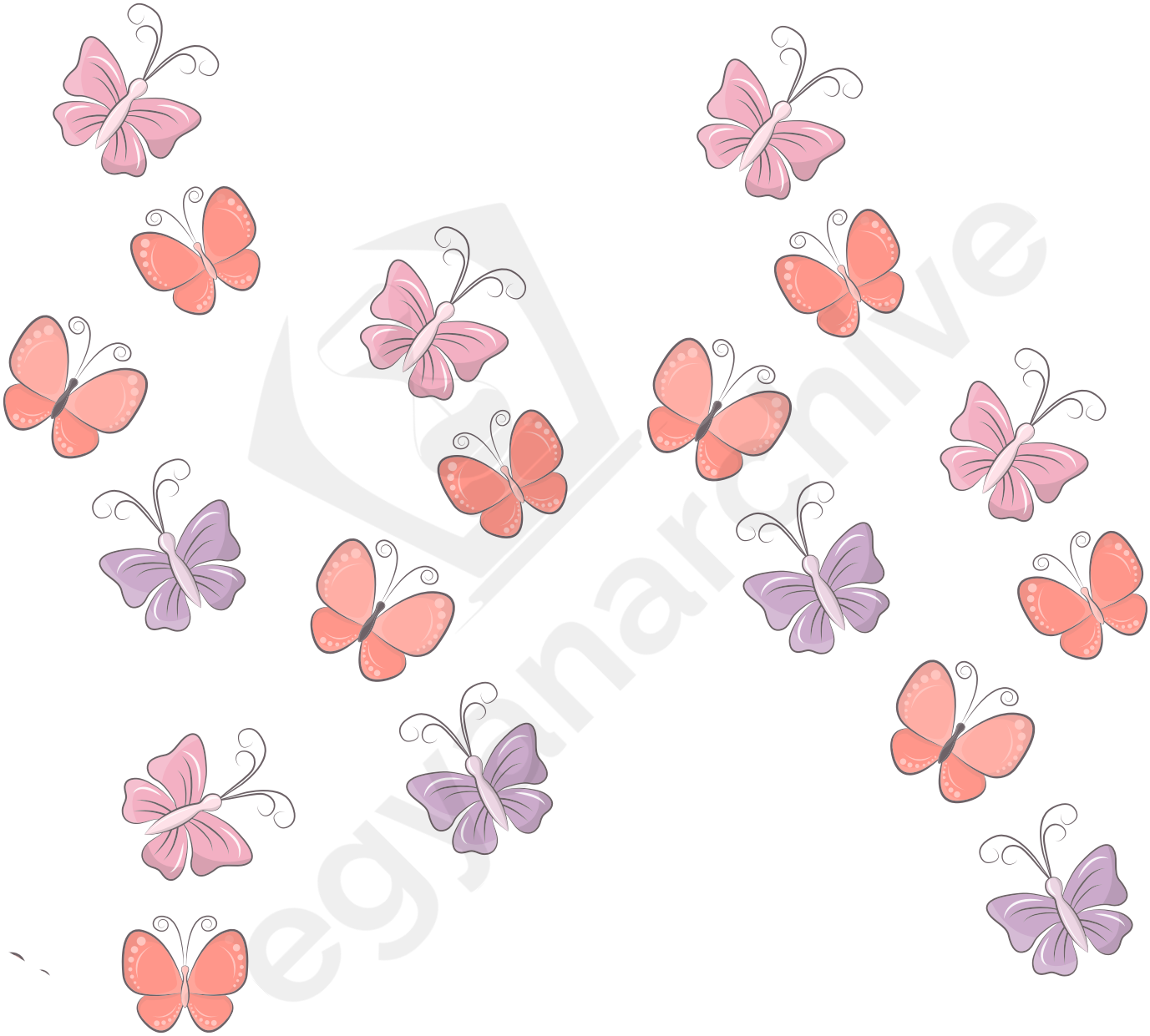

Count the image below & trace the right box

10	18	17

How Many You Can Count?

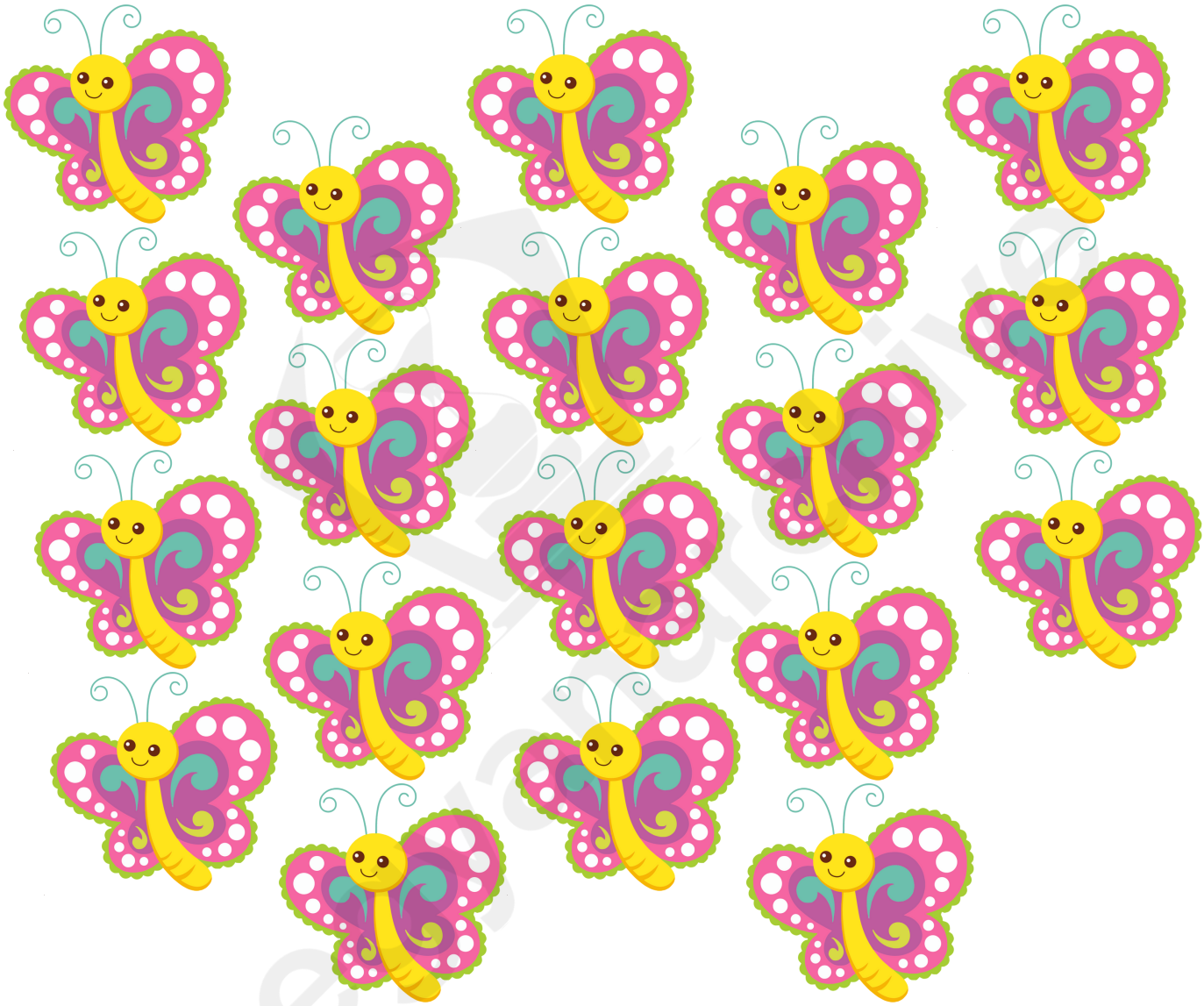

Count the image below & trace the right box

18	10	19

How Many You Can Count?

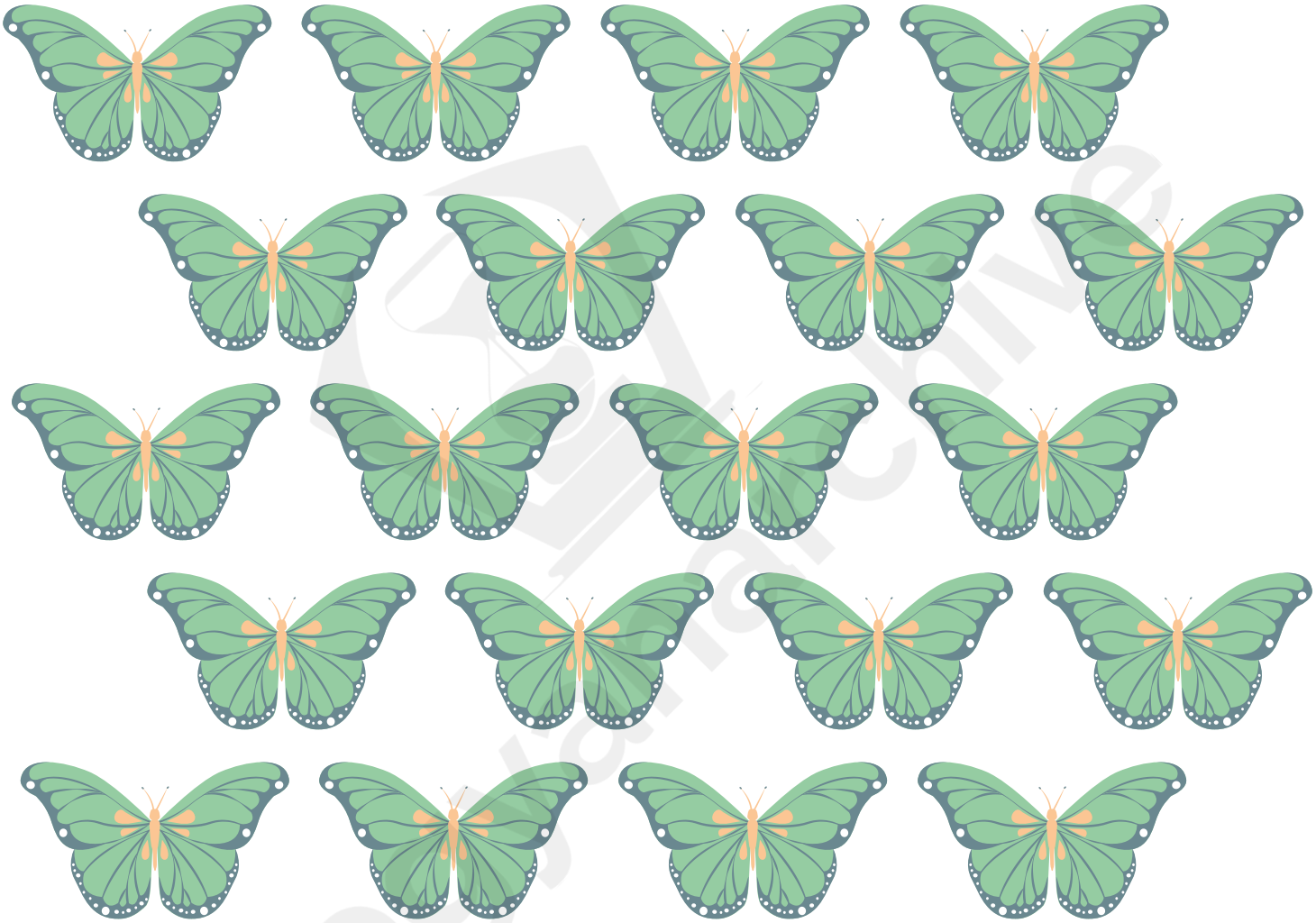

Count the image below & trace the right box

20	19	17

eduarchive